Volume of a cuboid

Literacy

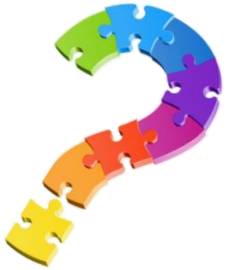

What are the similarities and differences of a cube and cuboid?

ROK (Retention of Knowledge)

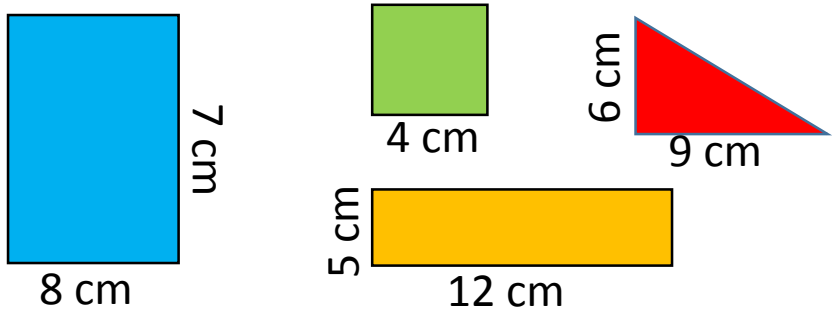

Find the area of the following shapes.

Memory

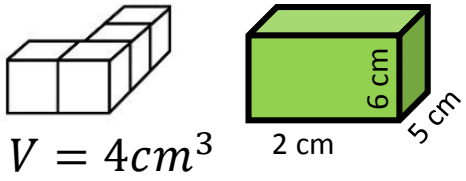

To find the volume either count the cubes or use the formula

$$Volume\ of\ a\ cuboid = Length \times Width \times Height$$

$V = 4cm^3$

$V = 2 \times 5 \times 6$

$V = 2 \times 30$

$V = 60cm^3$

Skill 1

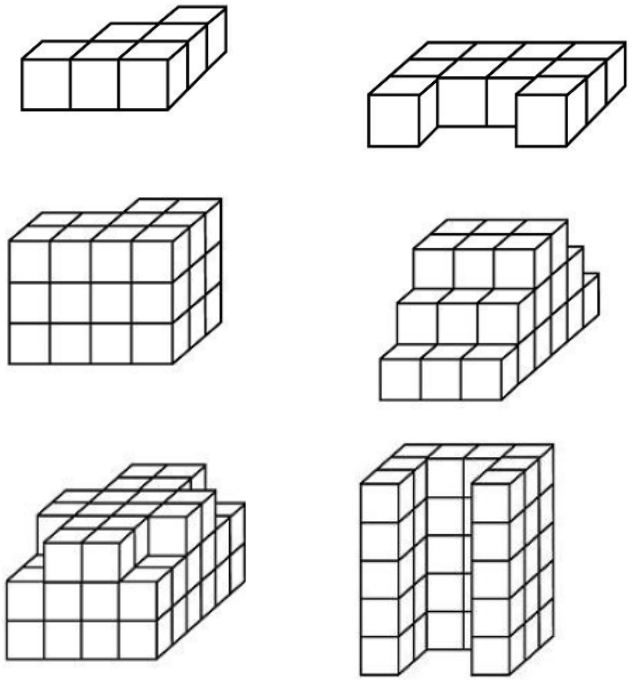

Find the volume of these shapes.

www.missbsresources.com

Skill 2

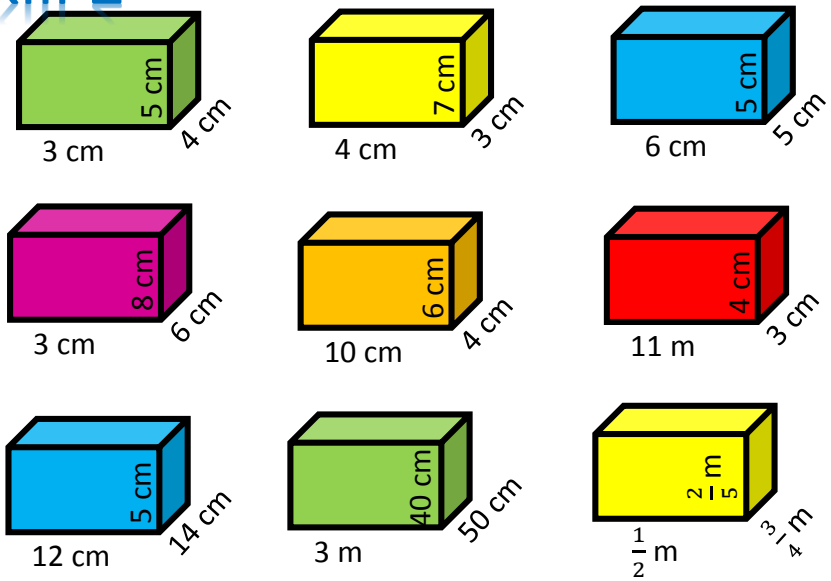

Find the volume of these cuboids.

Stretch

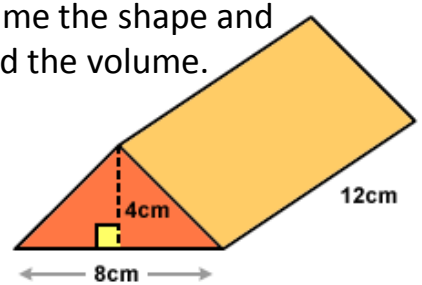

Name the shape and find the volume.

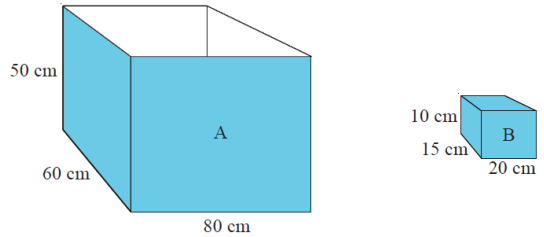

How many of Box B can be packed into Box A?

Skill 3

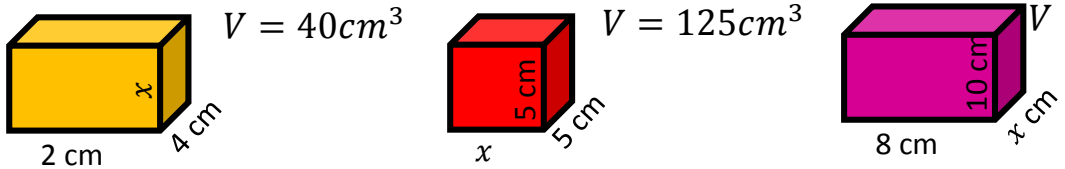

Find the missing lengths.

$V = 40cm^3$

$V = 125cm^3$

$V = 40\ cm^3$